Graphing Goldfish

You will receive a small amount of goldfish crackers. Sort the crackers by color and place on your graph. Add up each color and then your total number of fish.

ORANGE								
GREEN								
YELLOW								
RED								

ORANGE _____ GREEN _____ YELLOW _____ RED _____ TOTAL GOLDFISH

Copyright © TheTeachersCorner.net